Constant Velocity - WS#3 Physics

Date: _____ Name: _____ Pd.____

1.

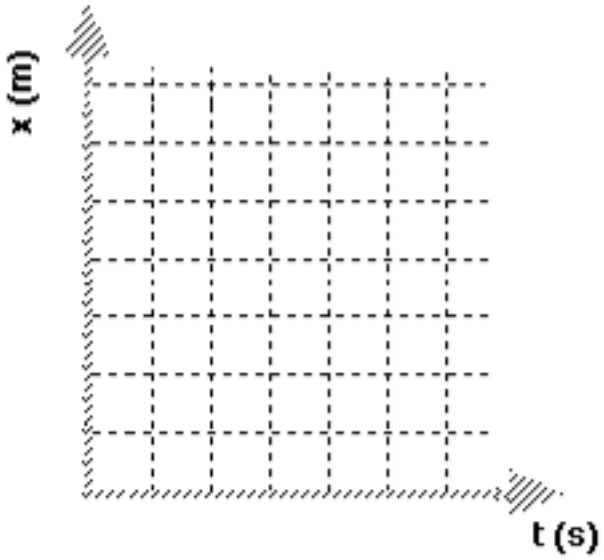

Robin, roller skating down a marked sidewalk, was observed to be at the following positions at the times listed below:

t (s)	x (m)
0.0	10.0
1.0	12.0
2.0	14.0
5.0	20.0
8.0	26.0
10.0	30.0

a. Plot a position vs. time graph for the skater.

b. How far from the starting point was he at t = 6s? How do you know?

c. Write a mathematical model to describes the skater's motion.

d. Was his speed constant over the entire interval? How do you know?

Constant Velocity - WS#3 Physics

Date: _____ Name: _____ Pd.____

2.

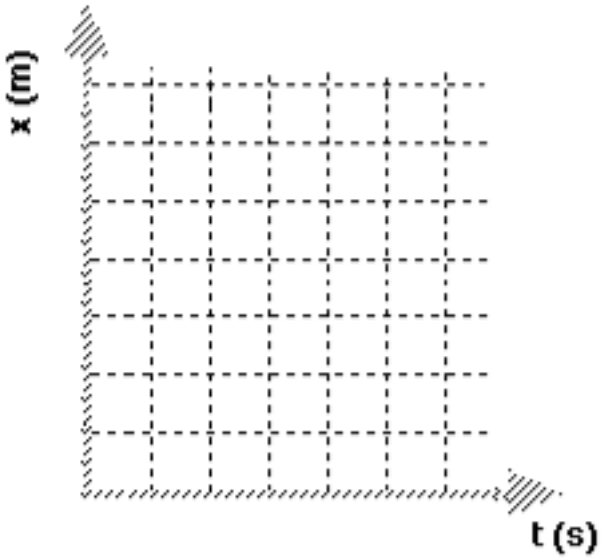

The following data were obtained for a second trial:

t (s)	x (m)
0.0	4.0
2.0	10.0
4.0	16.0
6.0	22.0
8.0	28.0
10.0	34.0

a. Plot the position vs. time graph for the skater.

b. How far from the starting point was he at t = 5s? How do you know?

c. Was his speed constant? If so, what was it?

d. In the first trial the skater was further along at 2s than he was in the second trial. Does this mean that he was going faster? Explain your answer.

Constant Velocity - WS#3 Physics

Date: _____ Name: _____ Pd.____

3.

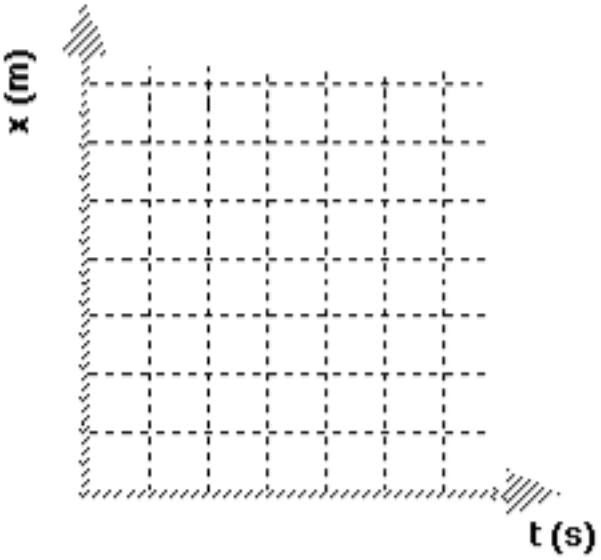

Suppose now that our skater was observed in a third trial. The following data were obtained:

t (s)	x (m)
0.0	0.0
2.0	6.0
4.0	12.0
6.0	12.0
8.0	8.0
10.0	4.0
12.0	0.0

a. Plot the position vs. time graph for the skater.

b. What do you think is happening during the time interval: t = 4s to t = 6s? How do you know?

c. What do you think is happening during the time interval: t = 6s to t = 12s? How do you know?

d. Determine the skater's average **speed** from t = 0s to t = 12s.

e. Determine the skater's average **velocity** from t = 0s to t = 12s.

Constant Velocity - WS#3 Physics

Date: _____ Name: _____ Pd.____

4. Rank the following:

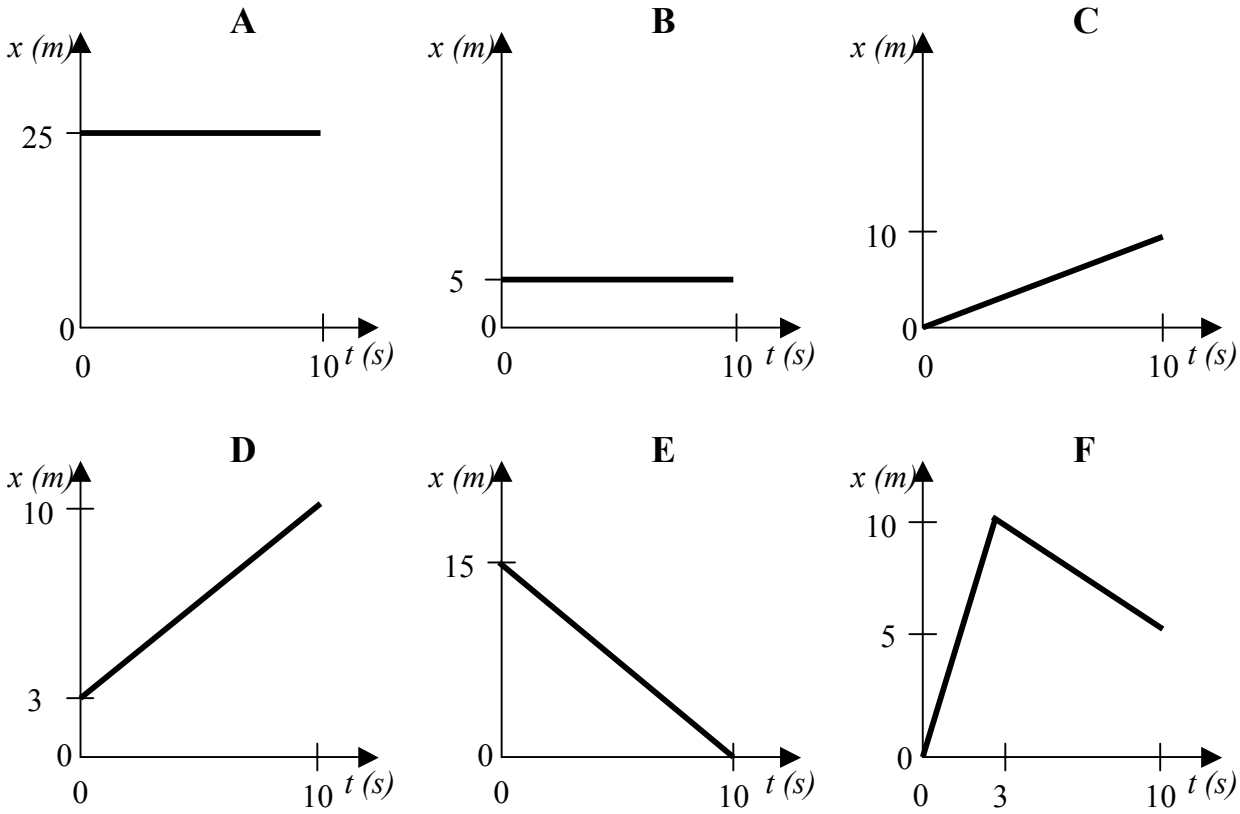

a. Rank the graphs according to which show the greatest **average velocity** from the beginning to the end of the motion. (Zero is greater than negative, and ties are possible.)

Most pos. v 1_____ 2_____ 3_____ 4_____ 5_____ 6_____ Most neg. v

Explain your reasoning for your ranking:

b. Rank the graphs according to which show the greatest **average speed** from the beginning to the end of the motion.

Greatest 1_____ 2_____ 3_____ 4_____ 5_____ 6_____ Least

Explain your reasoning for your ranking: